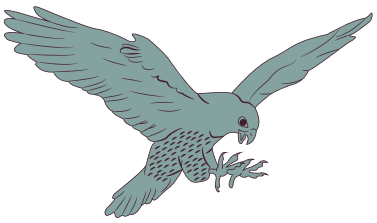

Falcon

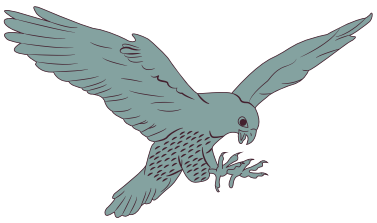

Coloring Pages

Available to download at
KidsArtnCraft.com

For personal and educational use only.

Falcon

Coloring Pages

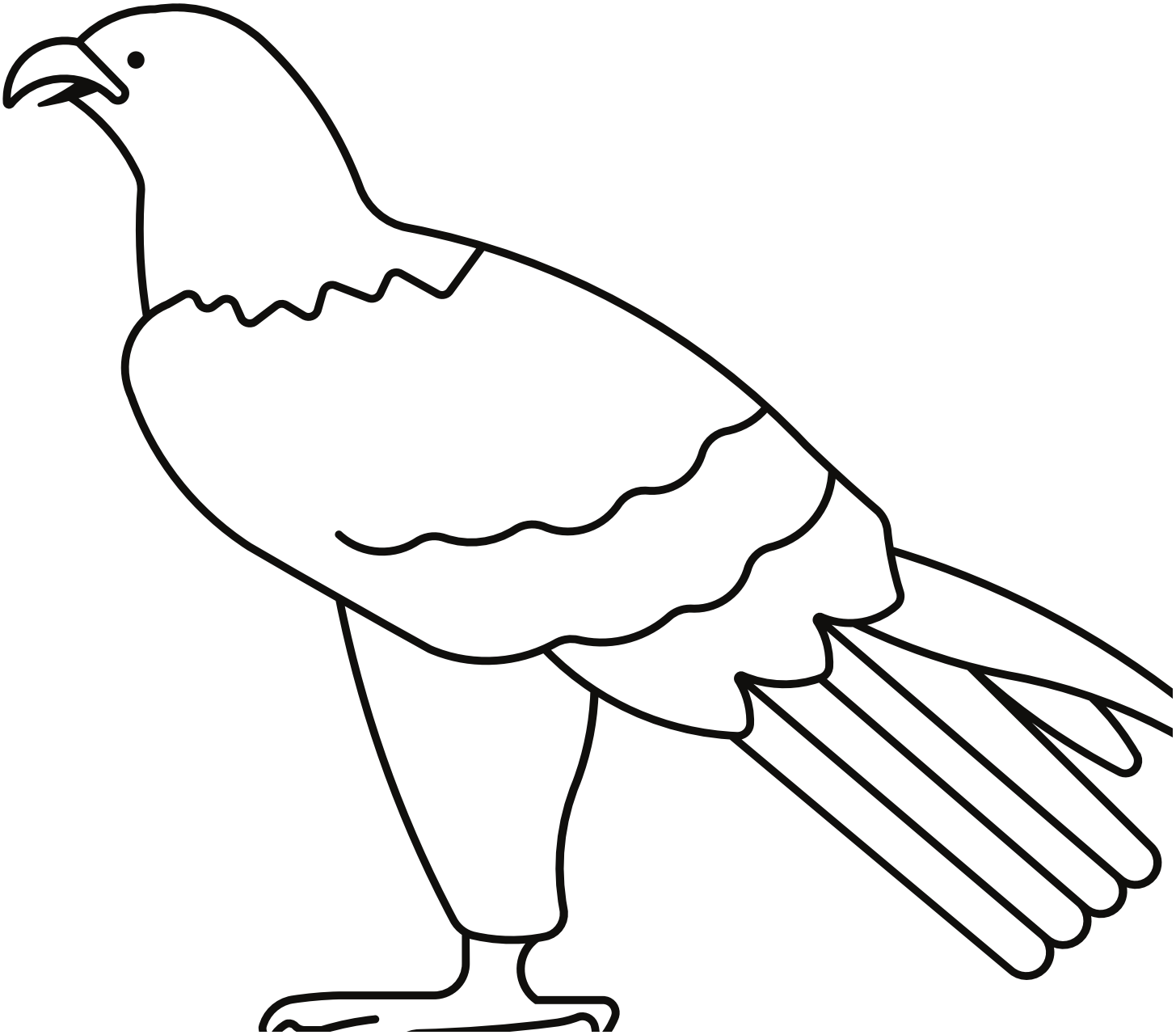

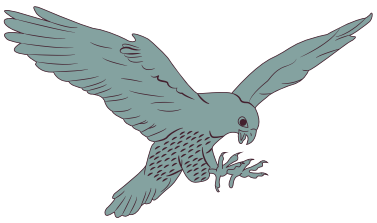

Available to download at

KidsArtnCraft.com

For personal and educational use only.

Falcon

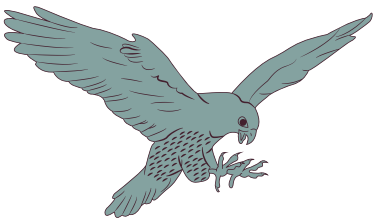

Coloring Pages

Available to download at
KidsArtnCraft.com

For personal and educational use only.

Falcon

Coloring Pages

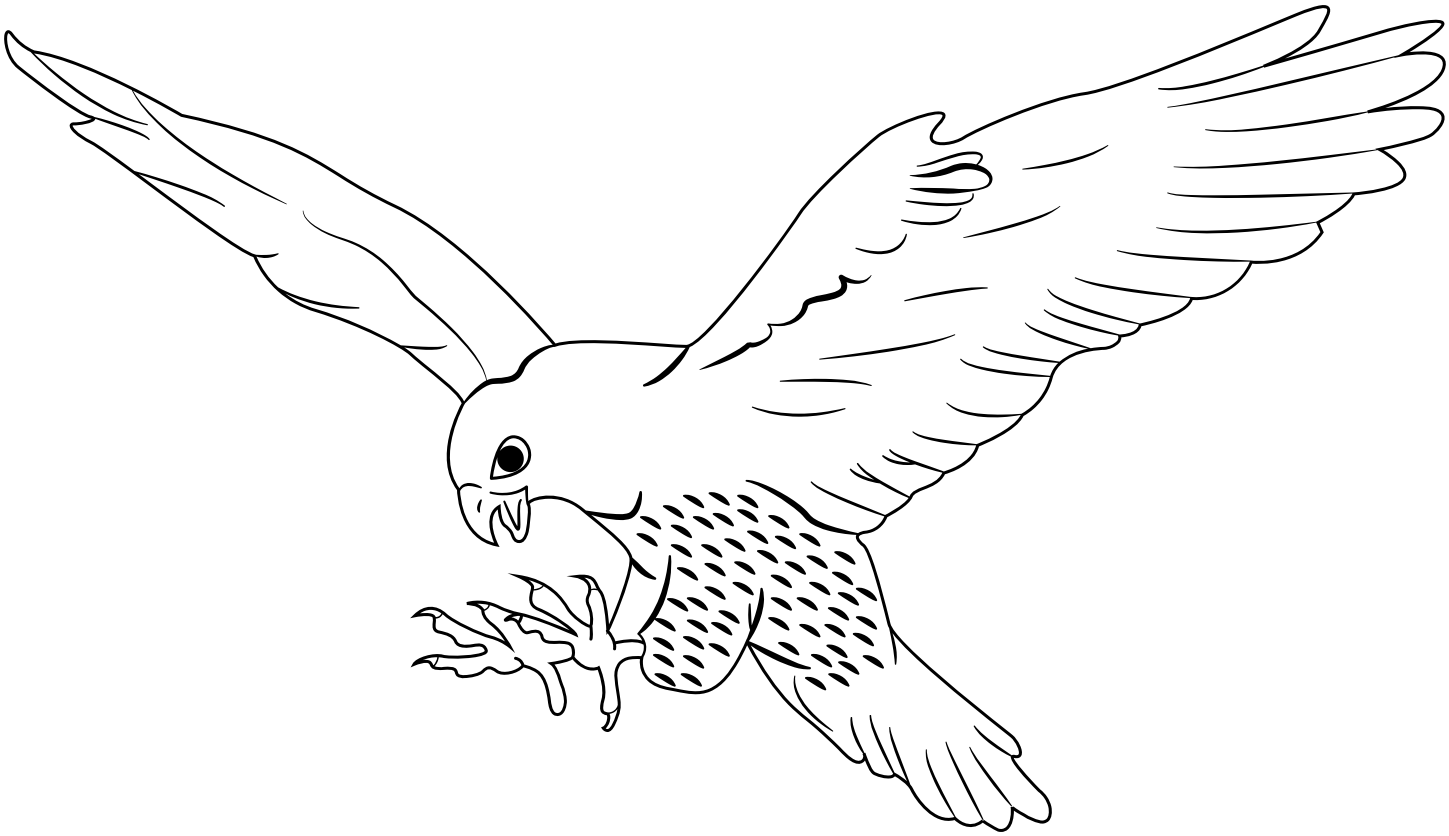

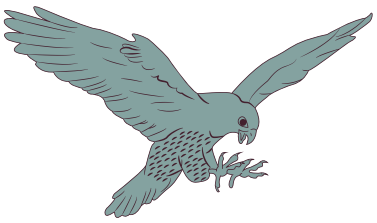

Available to download at

KidsArtnCraft.com

For personal and educational use only.

Falcon

Coloring Pages

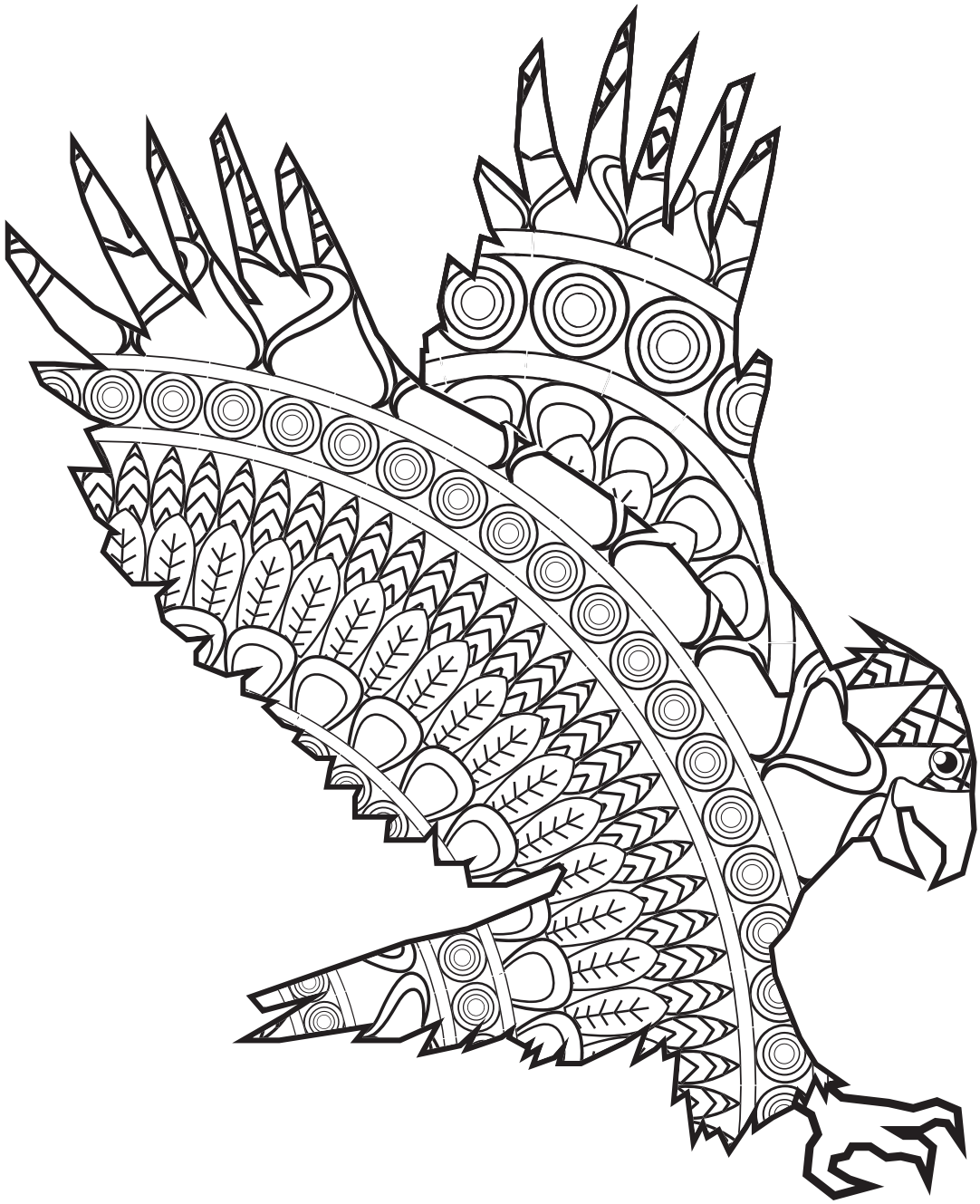

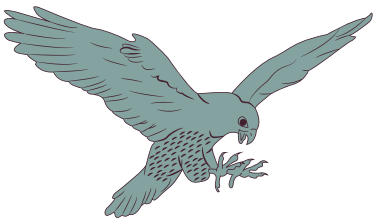

Available to download at

KidsArtnCraft.com

For personal and educational use only.

Falcon

Coloring Pages

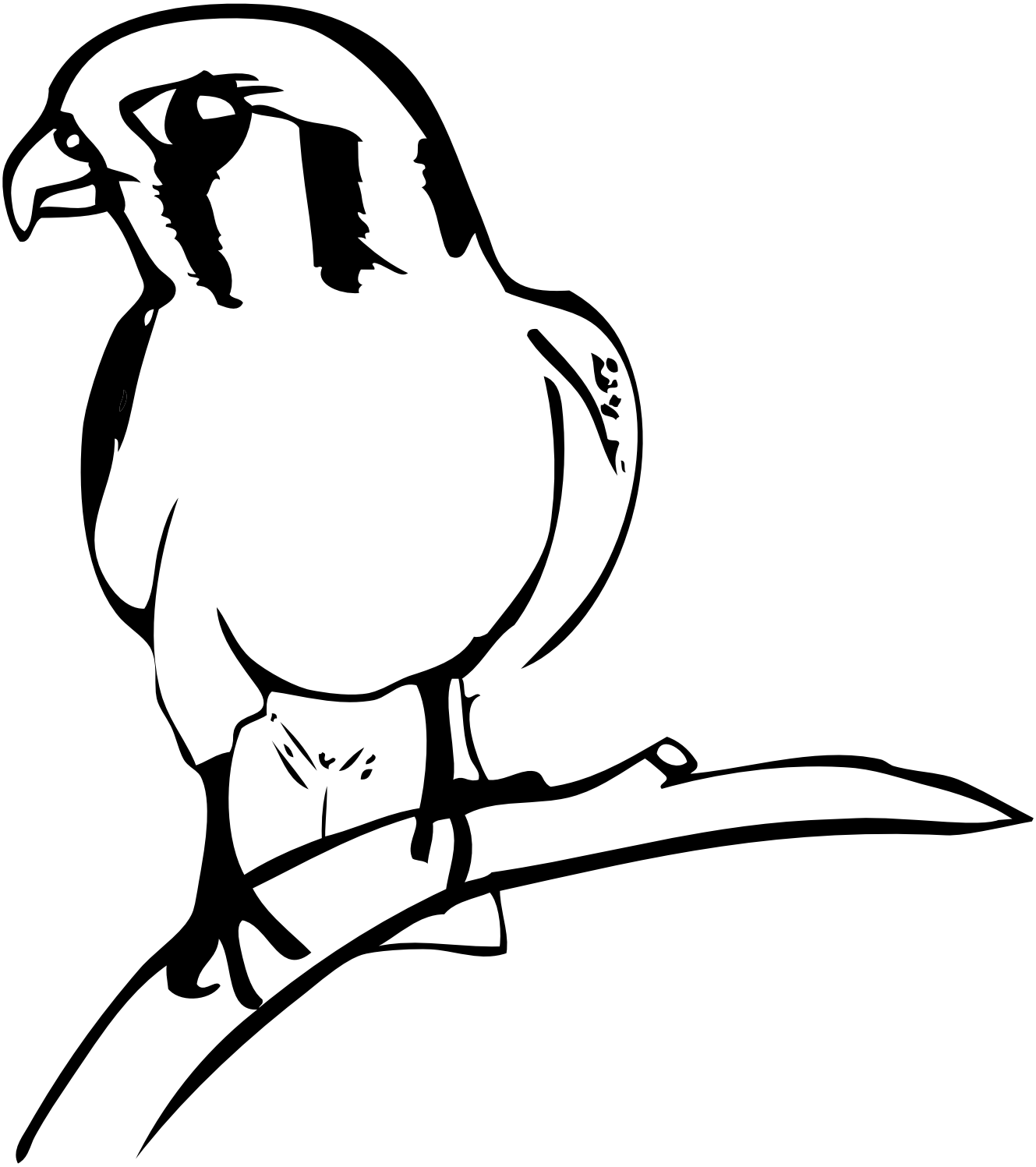

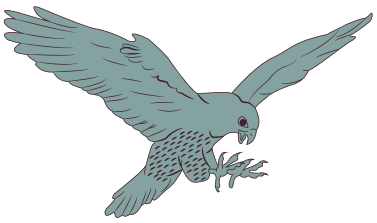

Available to download at

KidsArtnCraft.com

For personal and educational use only.

Falcon

Coloring Pages

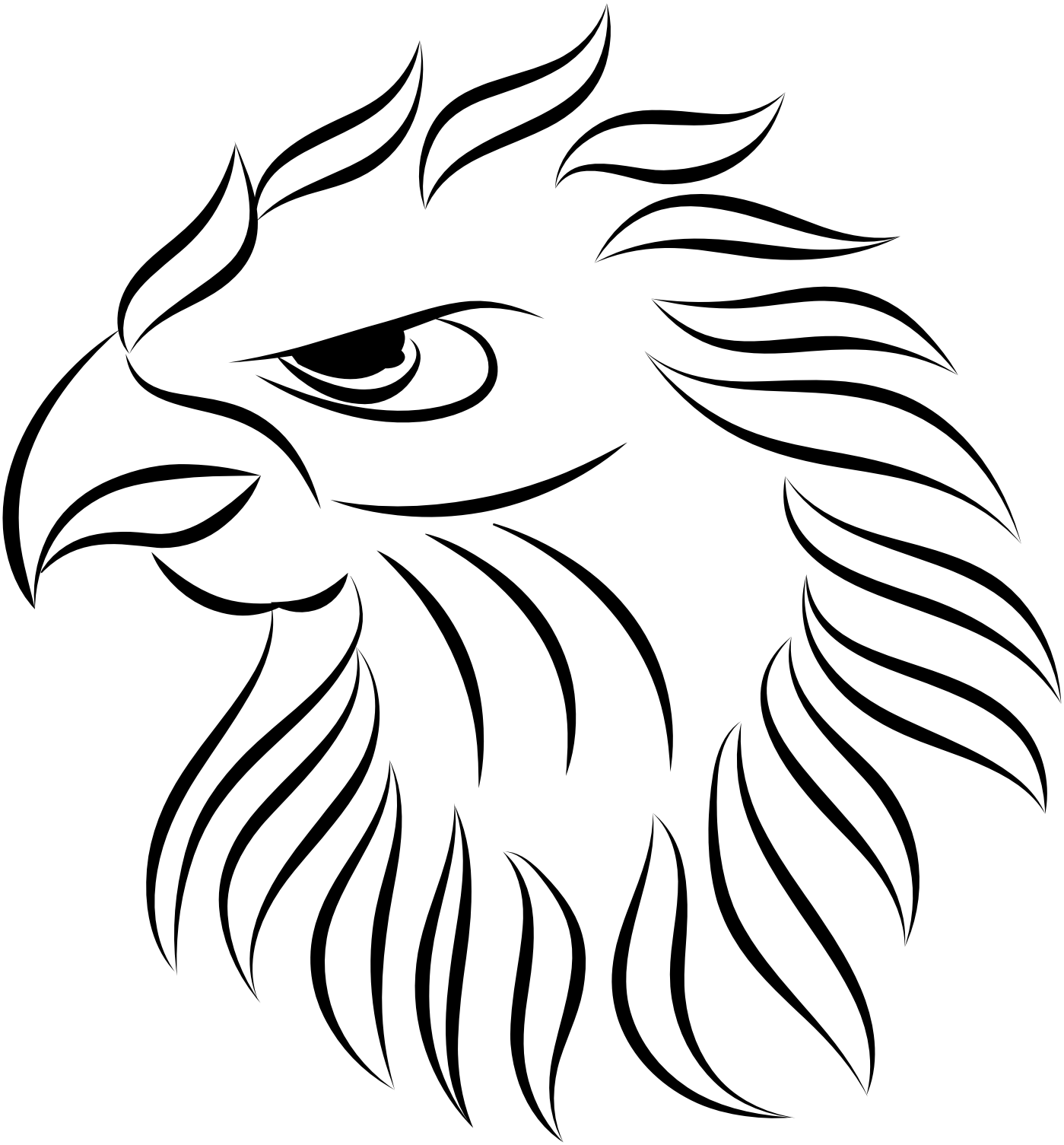

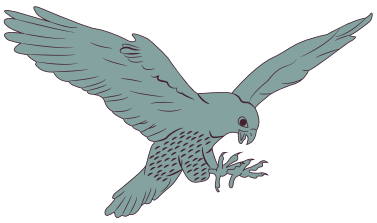

Available to download at

KidsArtnCraft.com

For personal and educational use only.

Falcon

Coloring Pages

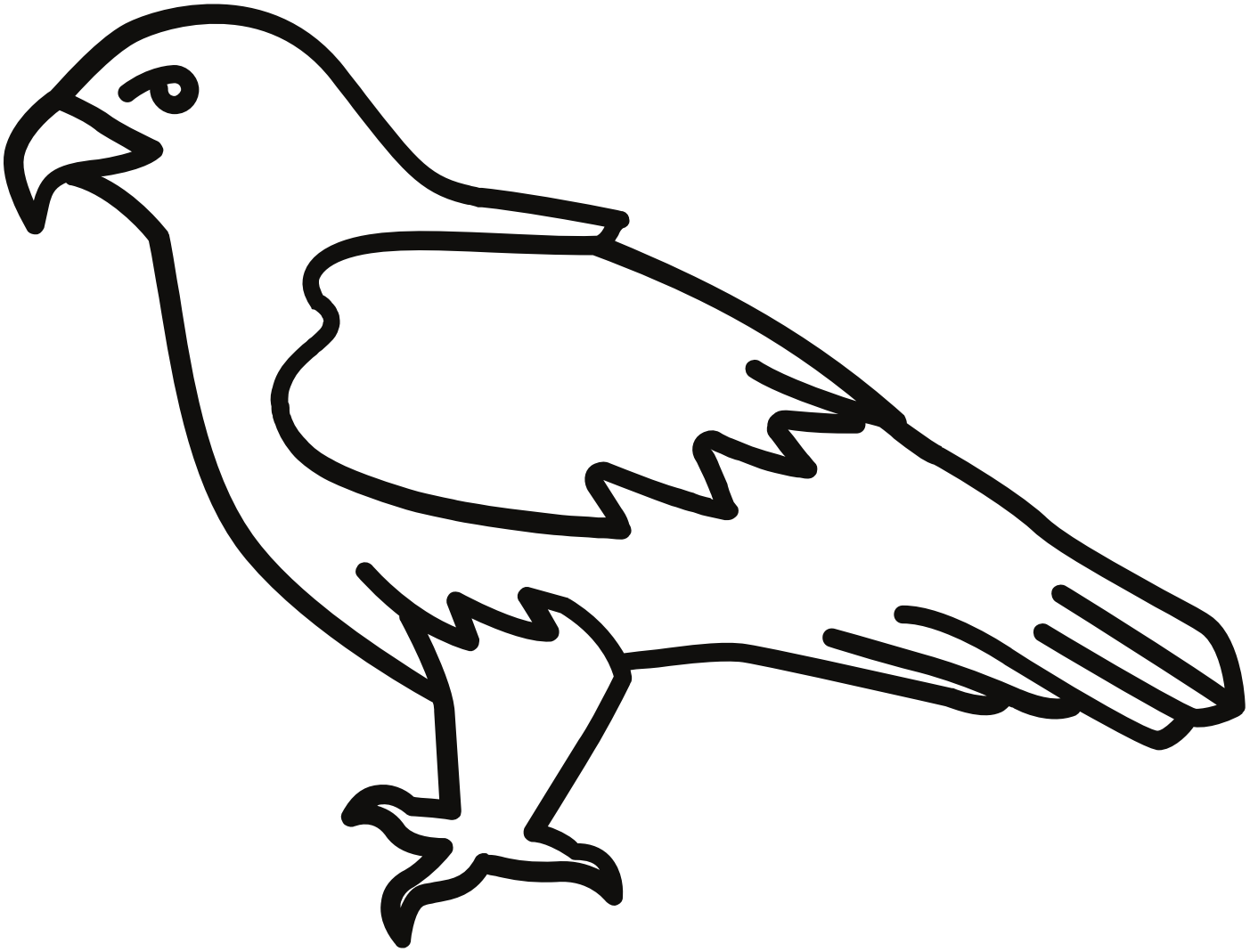

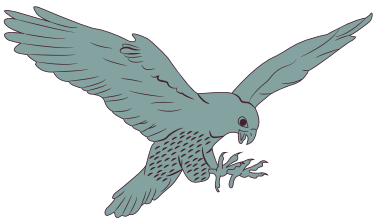

Available to download at

KidsArtnCraft.com

For personal and educational use only.

Falcon

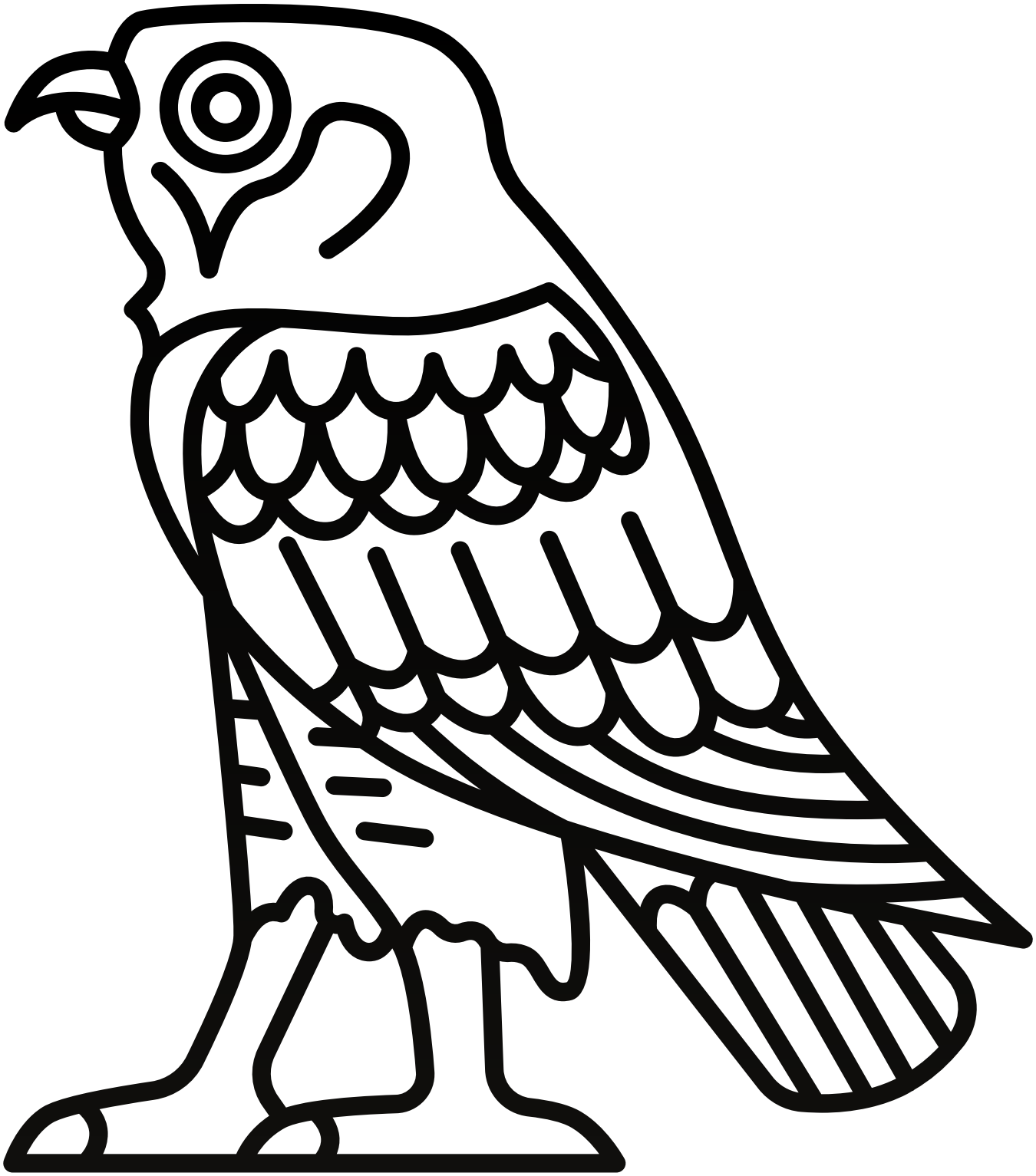

Coloring Pages

Available to download at

KidsArtnCraft.com

For personal and educational use only.

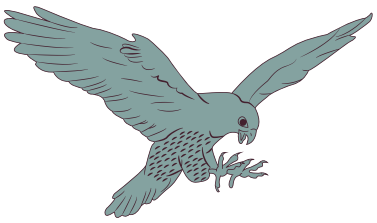

Falcon

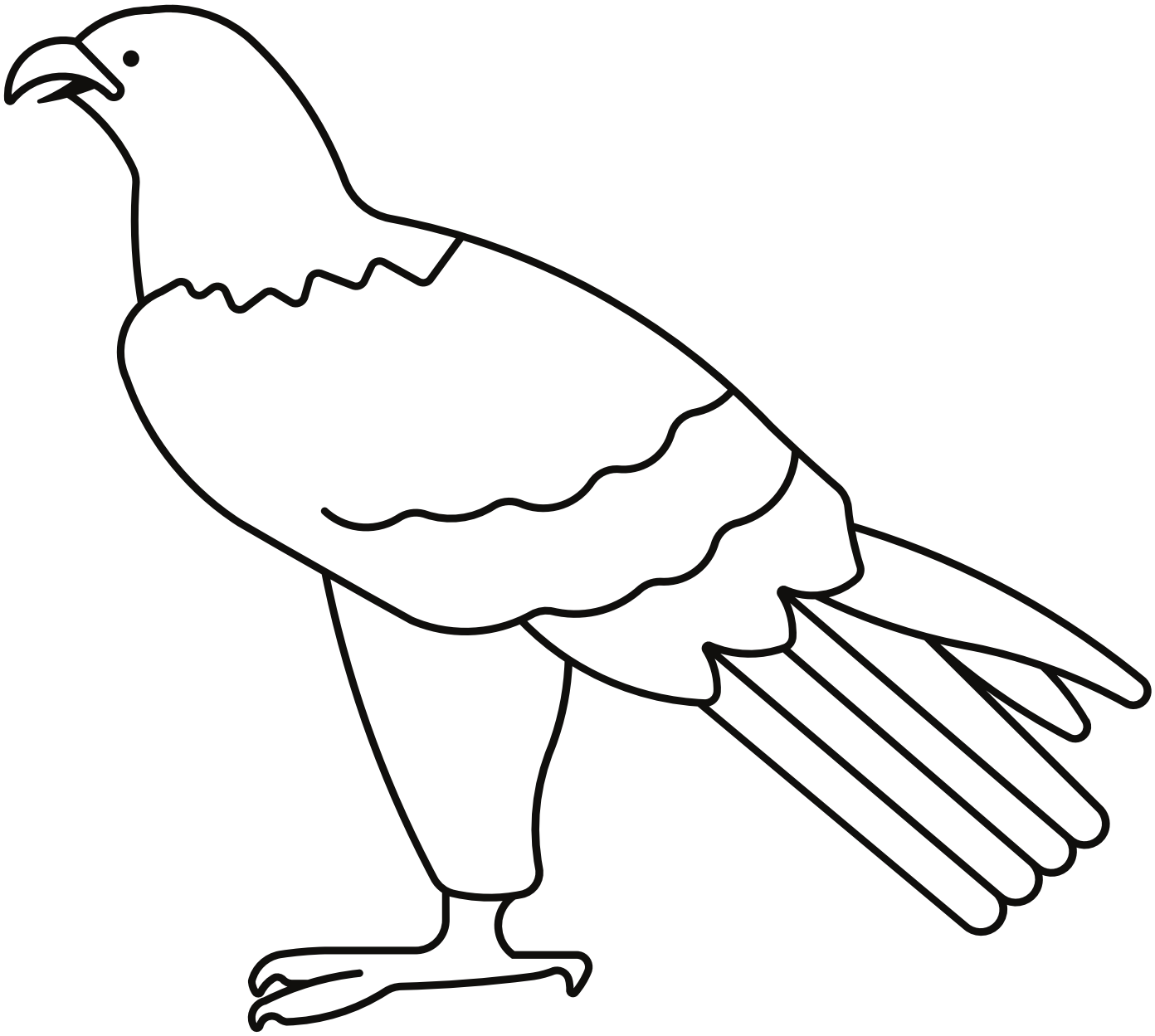

Coloring Pages

Available to download at

KidsArtnCraft.com

For personal and educational use only.

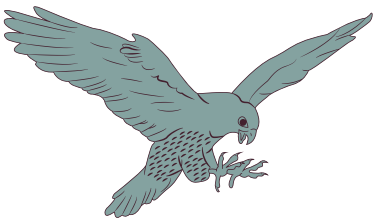

Falcon

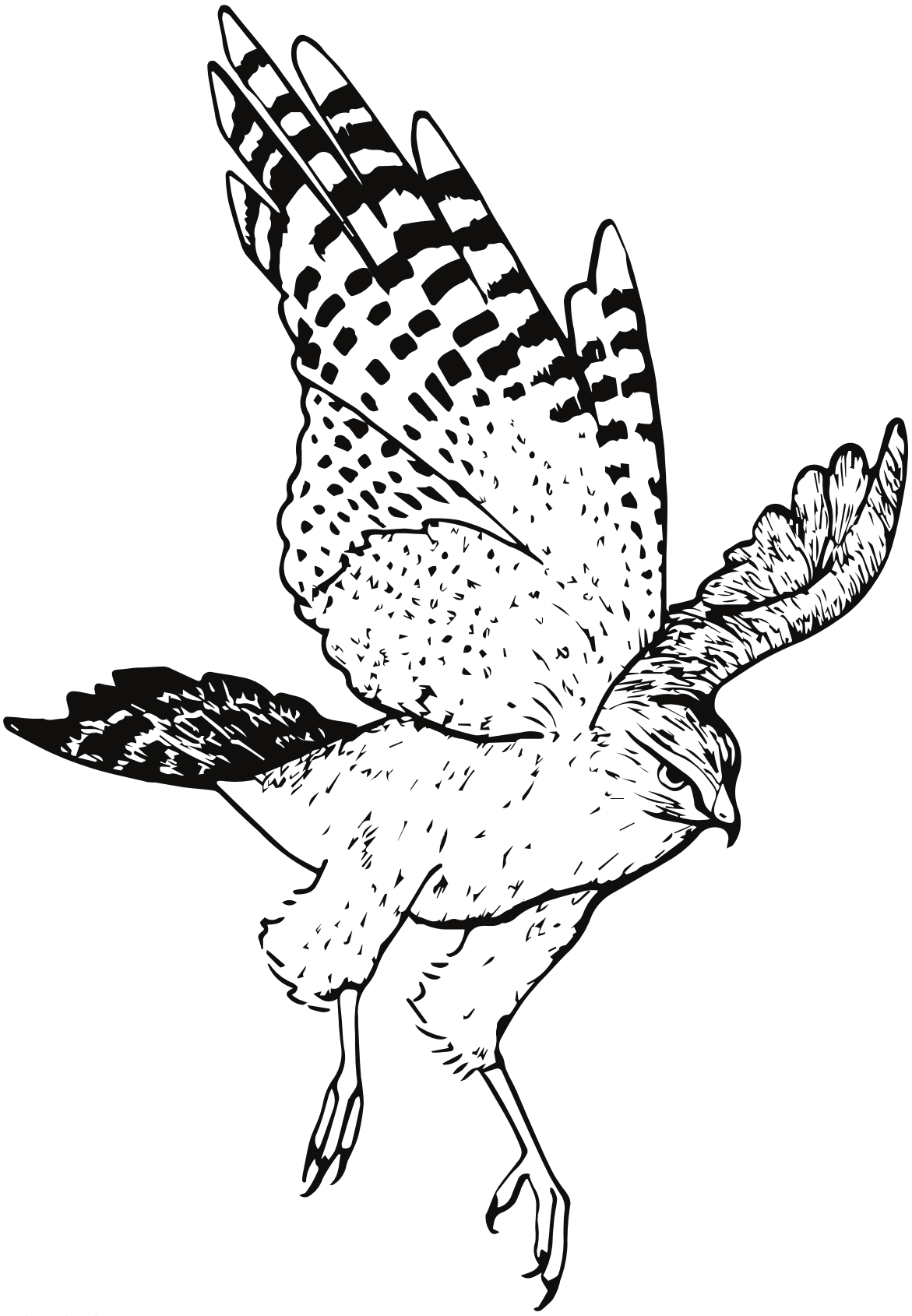

Coloring Pages

Available to download at

KidsArtnCraft.com

For personal and educational use only.

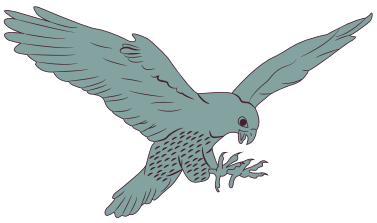

Falcon

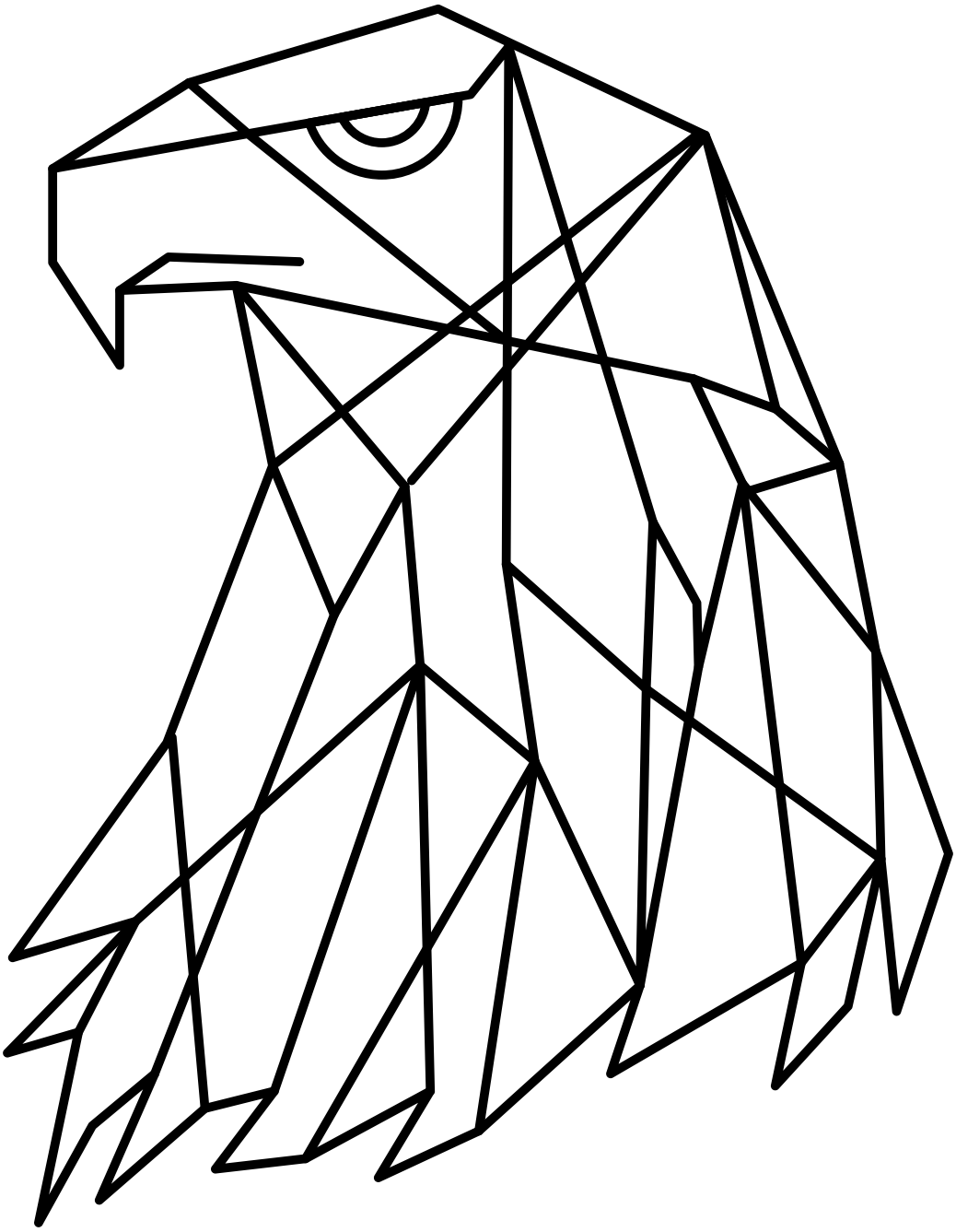

Coloring Pages

Available to download at

KidsArtnCraft.com

For personal and educational use only.

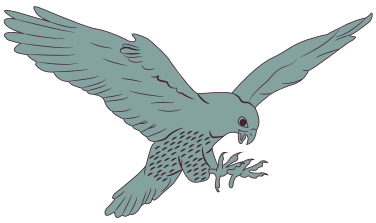

Falcon

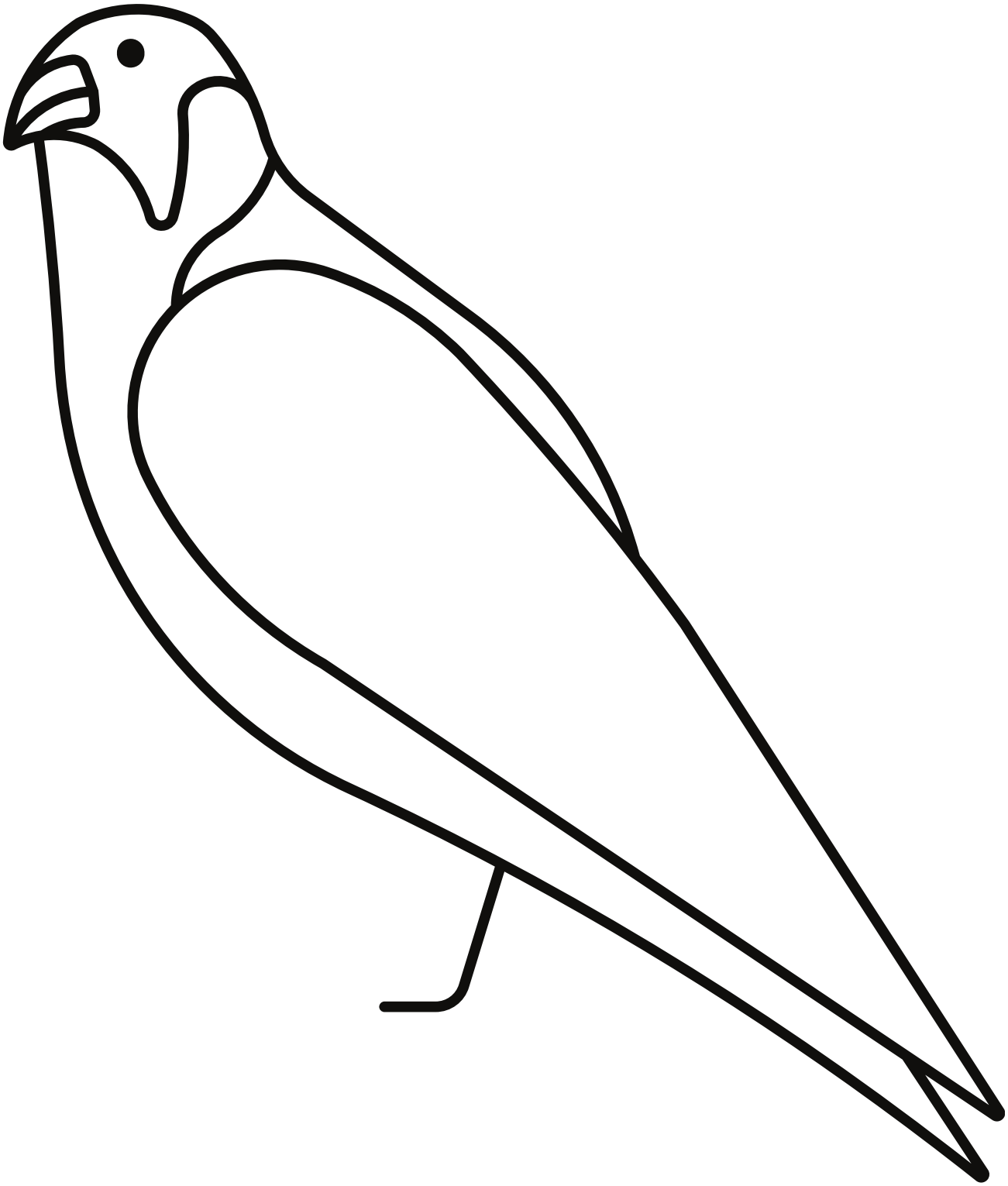

Coloring Pages

Available to download at

KidsArtnCraft.com

For personal and educational use only.

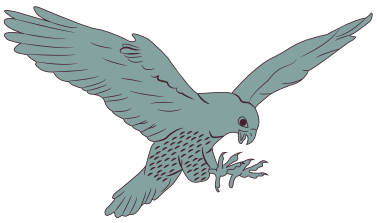

Falcon

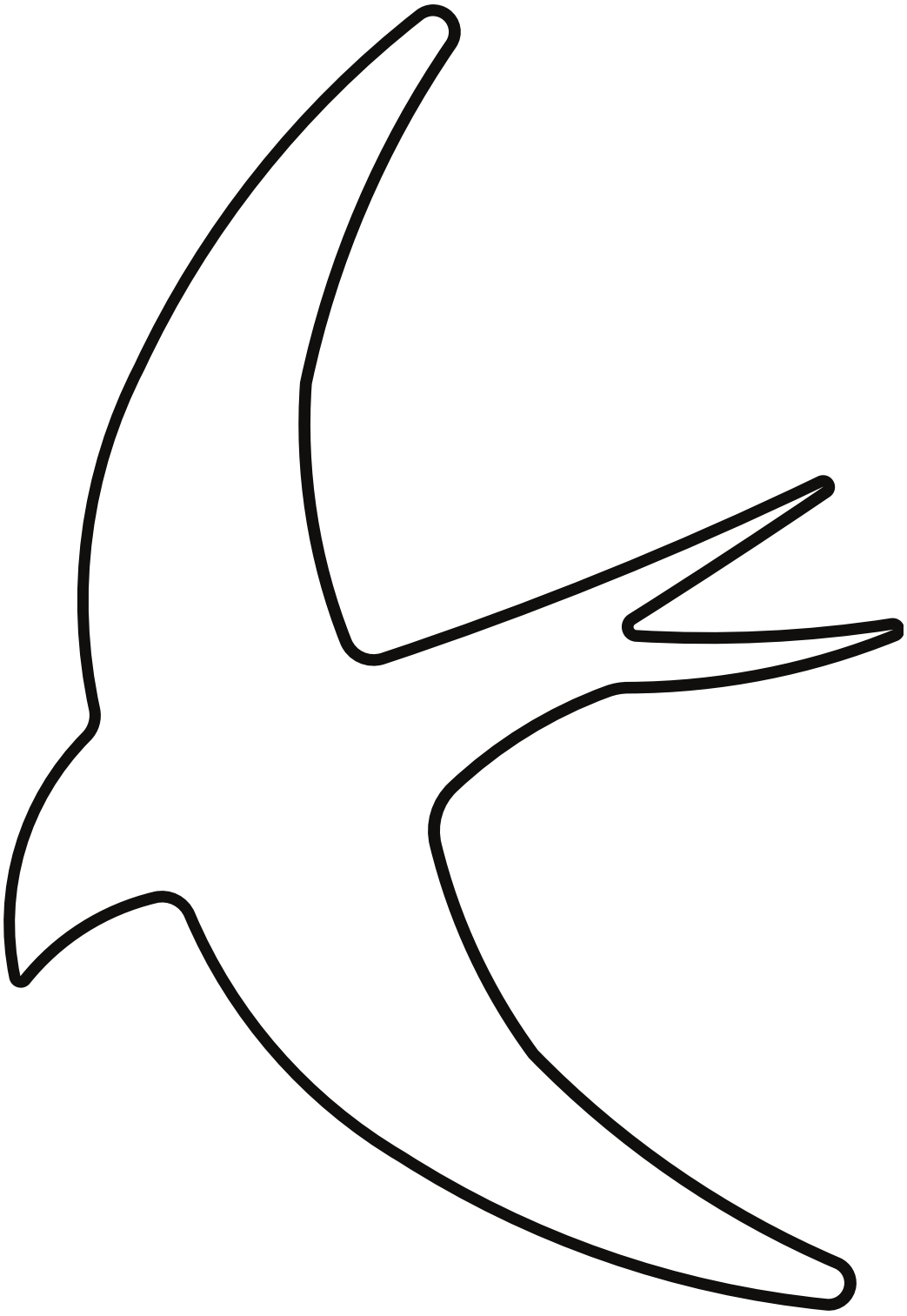

Coloring Pages

Available to download at

KidsArtnCraft.com

For personal and educational use only.

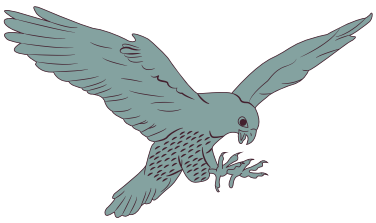

Falcon

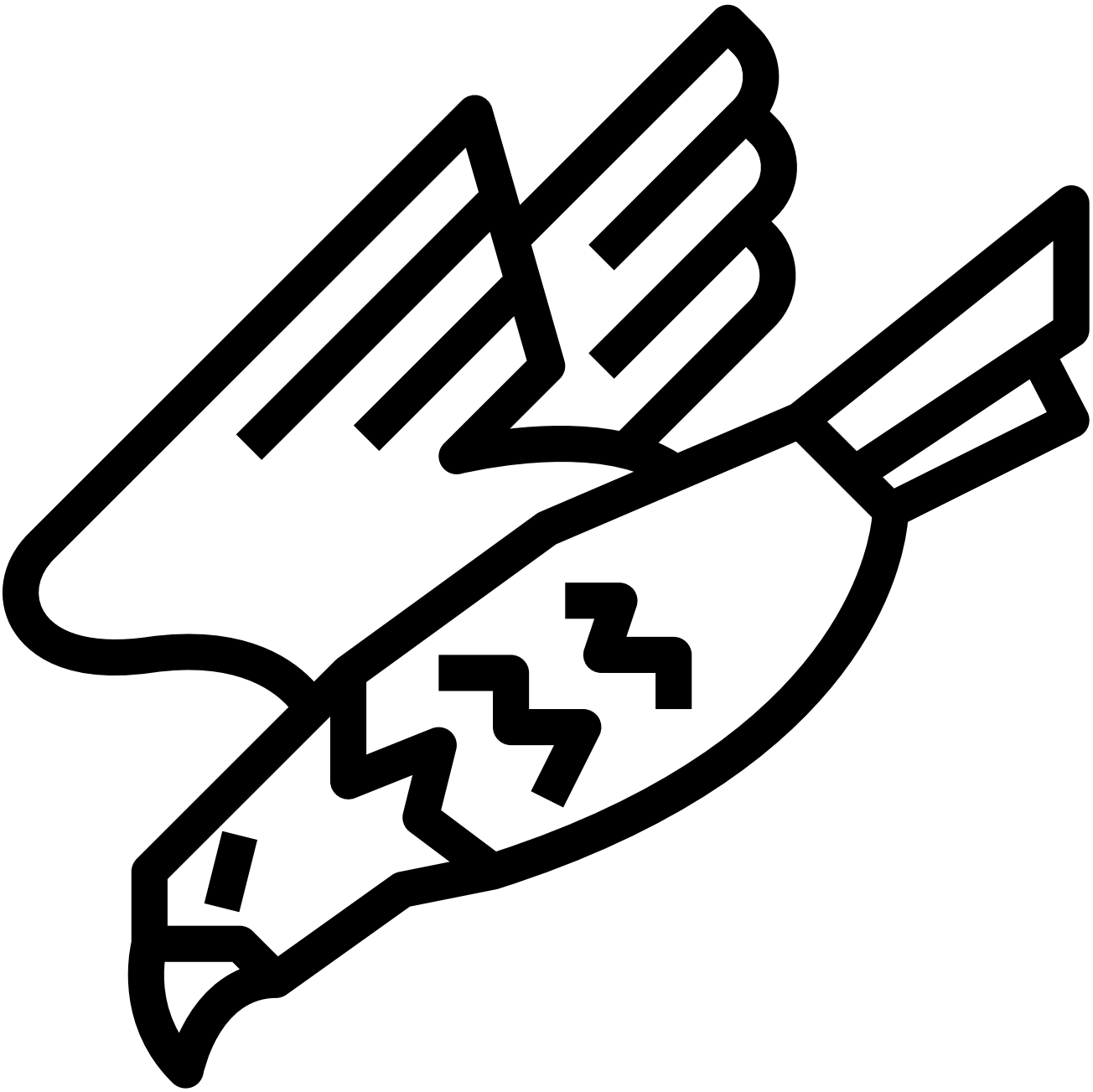

Coloring Pages

Available to download at

KidsArtnCraft.com

For personal and educational use only.

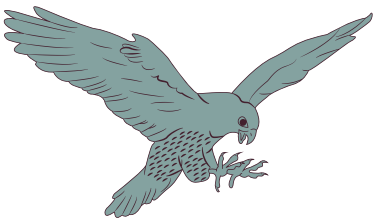

Falcon

Coloring Pages

Available to download at
KidsArtnCraft.com

For personal and educational use only.

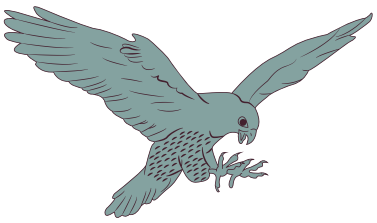

Falcon

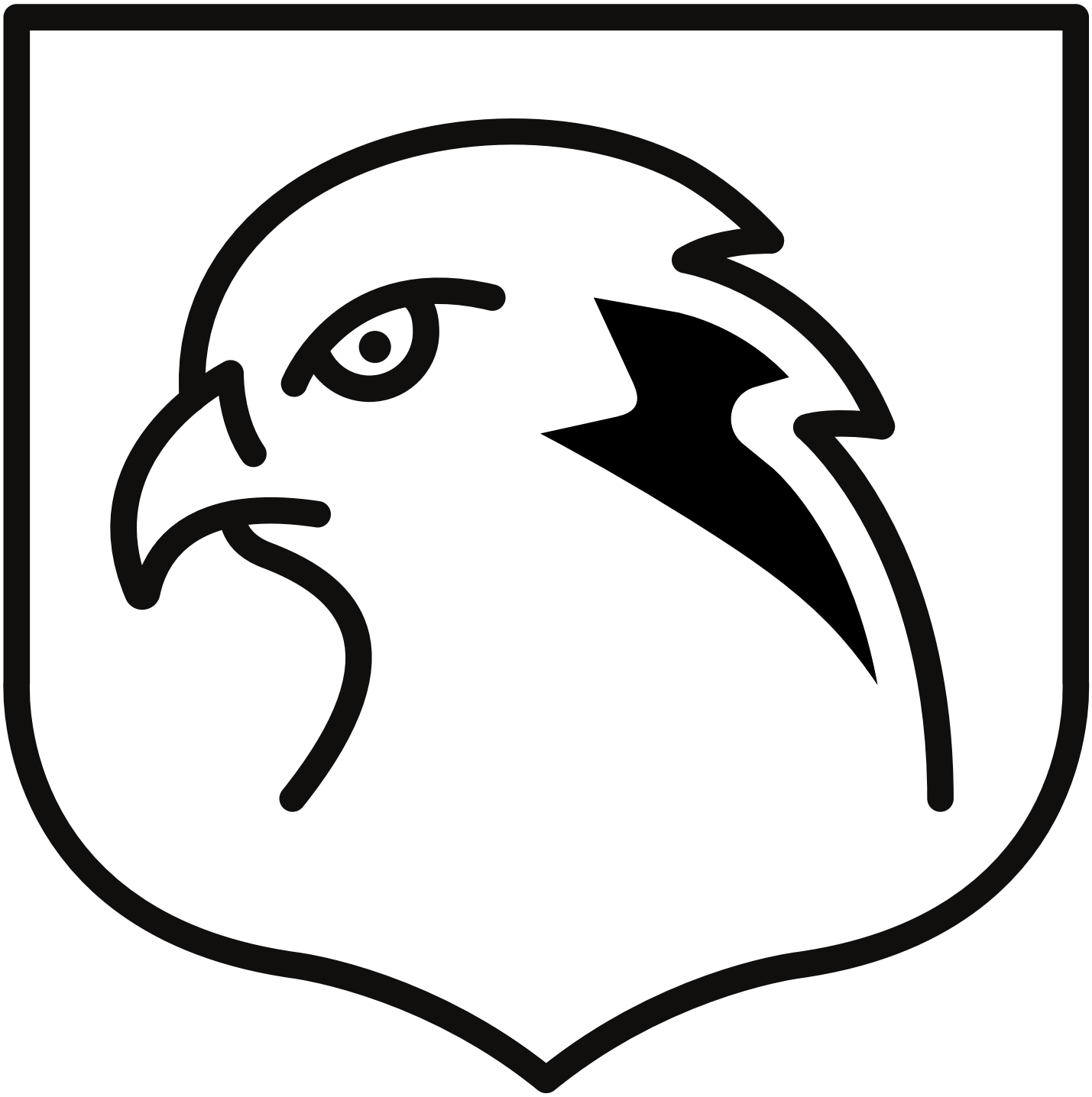

Coloring Pages

Available to download at

KidsArtnCraft.com

For personal and educational use only.

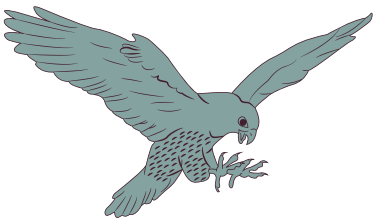

Falcon

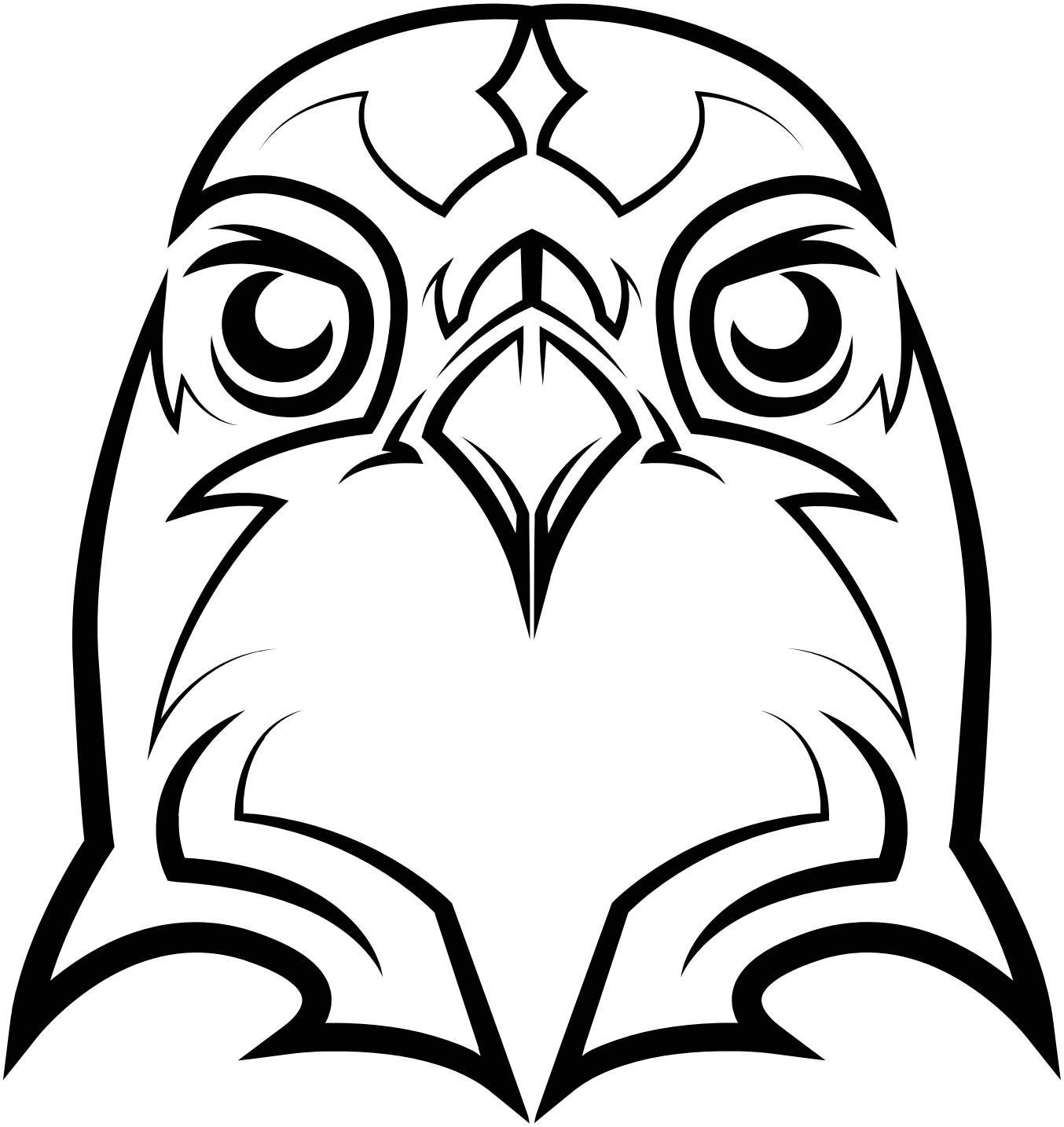

Coloring Pages

Available to download at

KidsArtnCraft.com

For personal and educational use only.

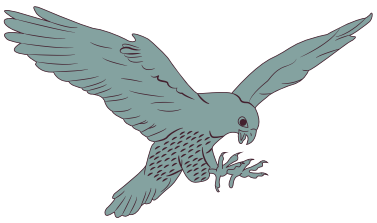

Falcon

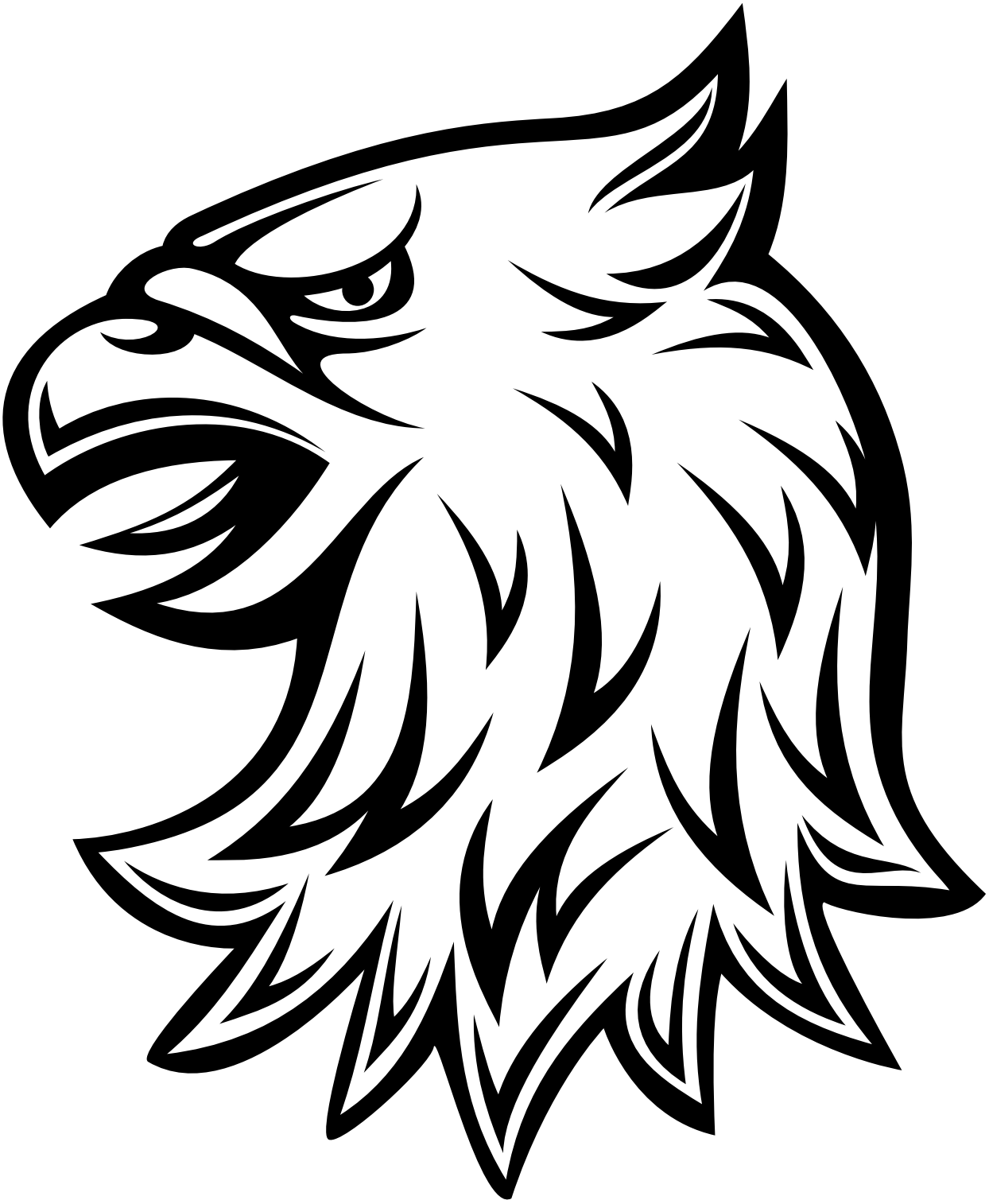

Coloring Pages

Available to download at

KidsArtnCraft.com

For personal and educational use only.

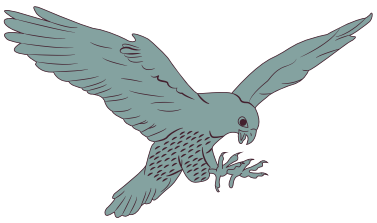

Falcon

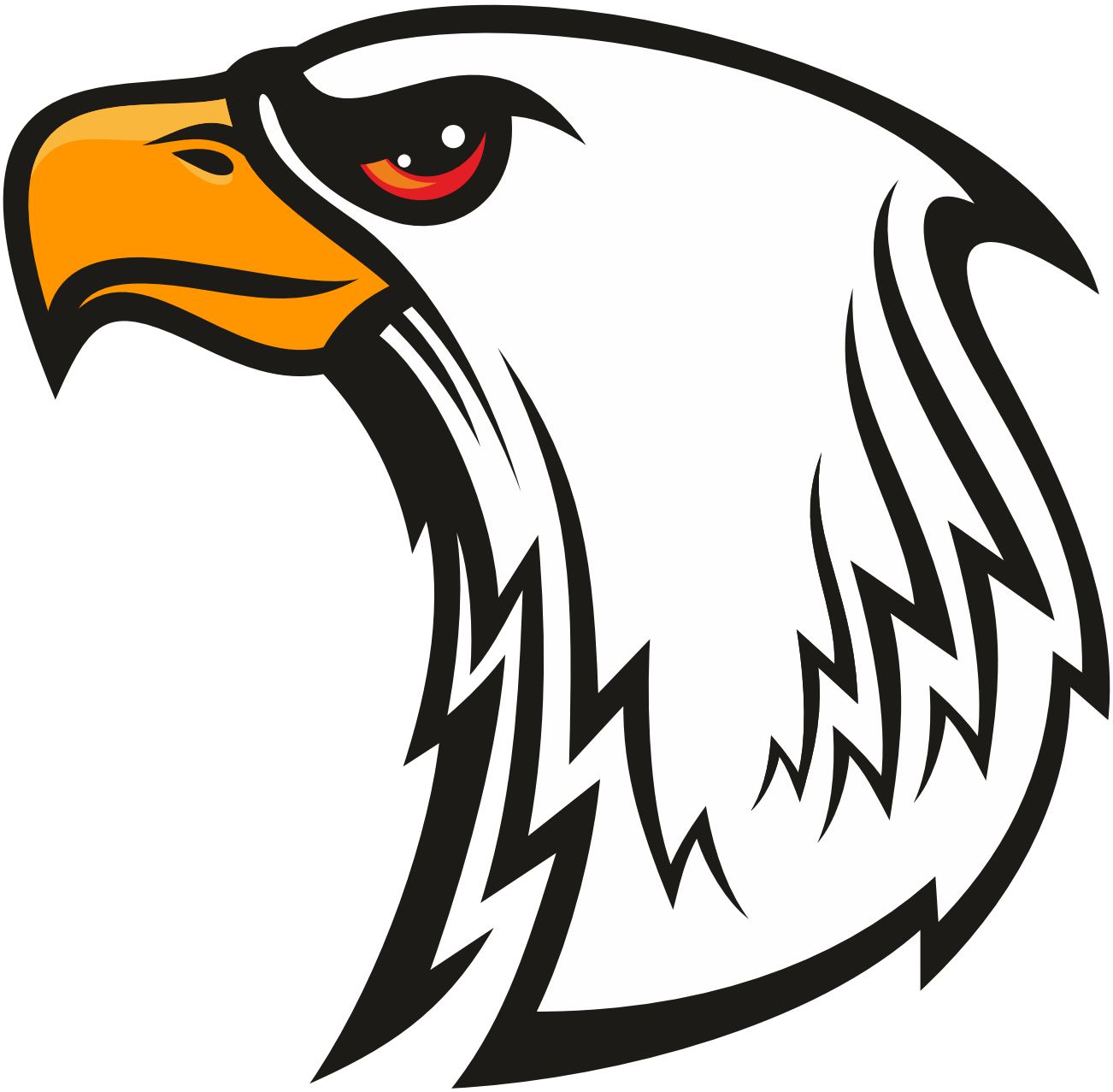

Coloring Pages

Available to download at

KidsArtnCraft.com

For personal and educational use only.

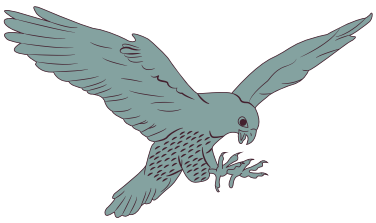

Falcon

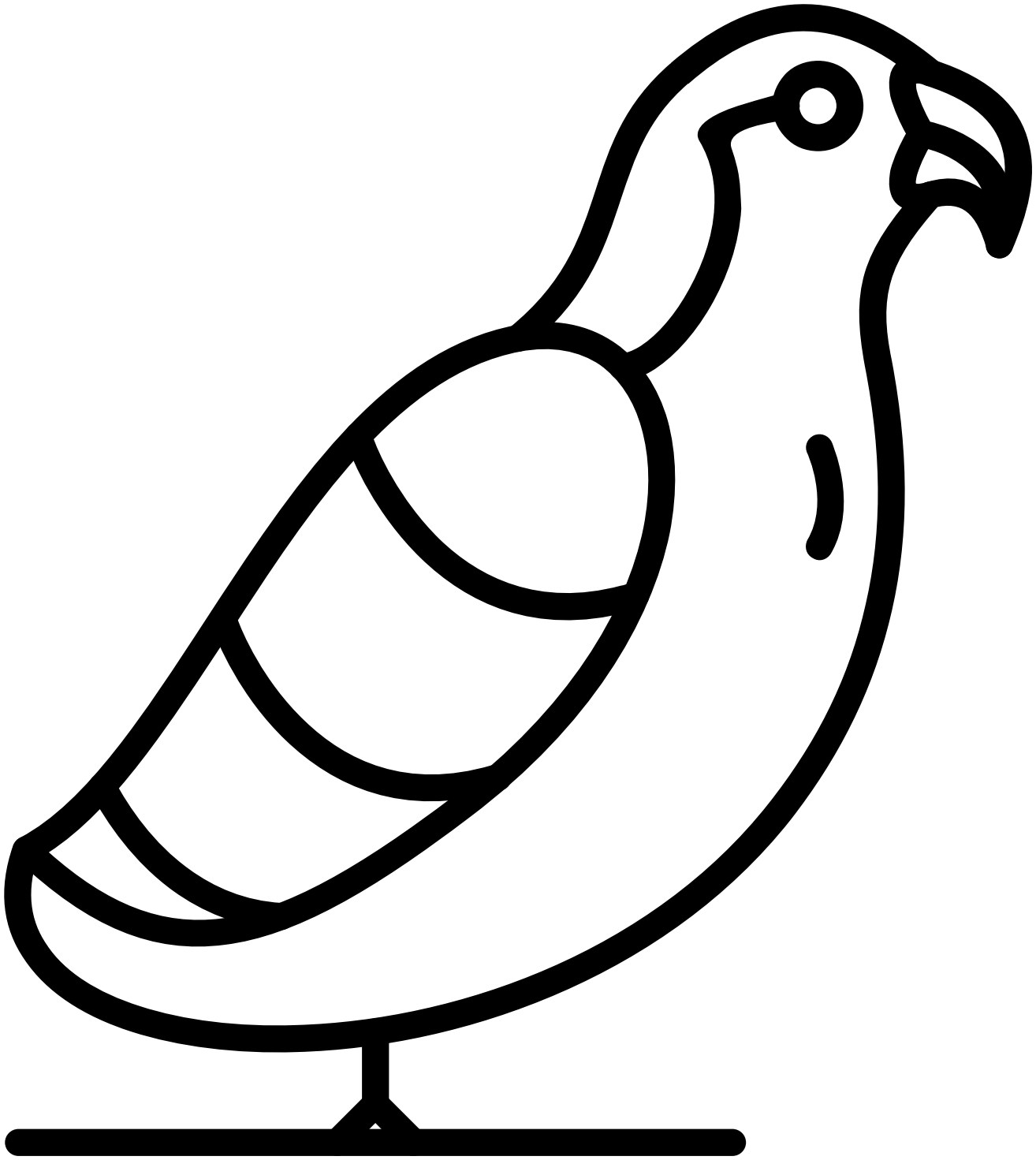

Coloring Pages

Available to download at

KidsArtnCraft.com

For personal and educational use only.

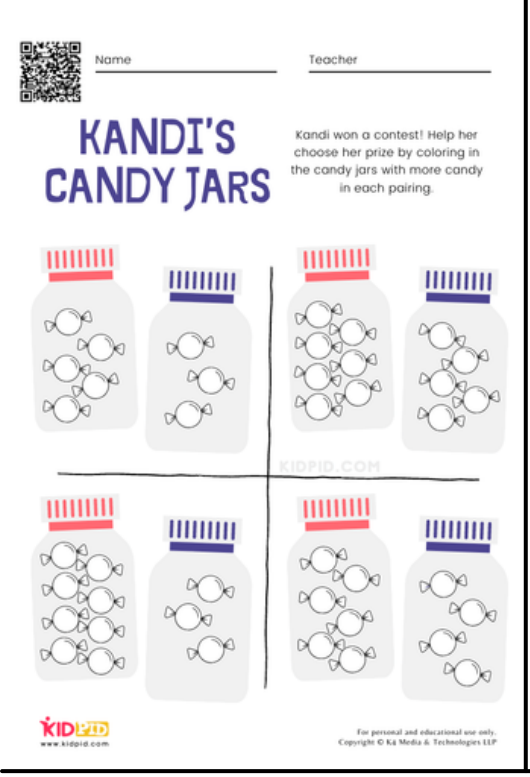

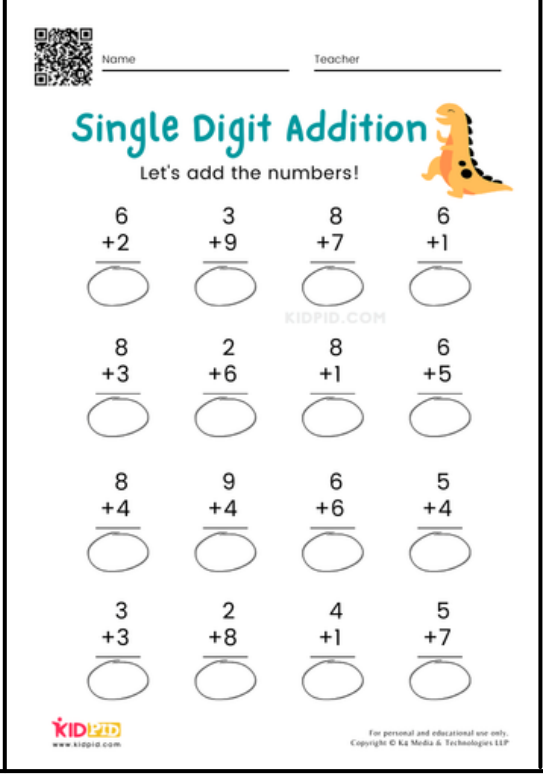

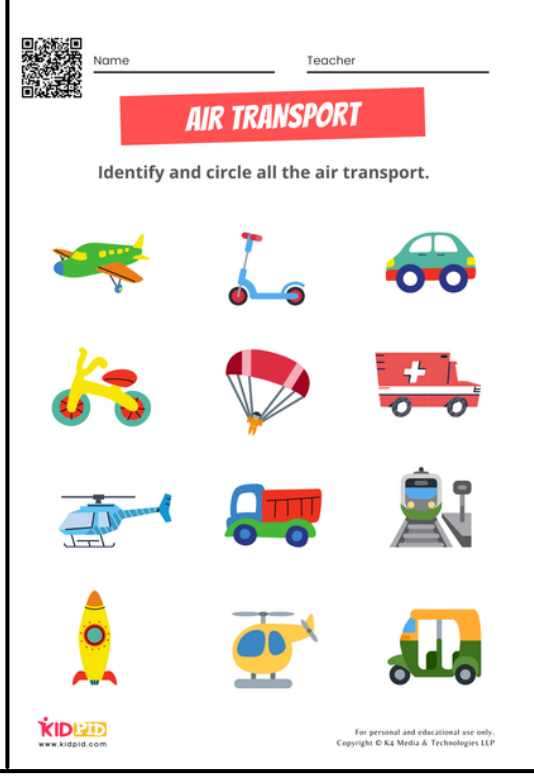

KIDPID

FREE PRINTABLES

download from Kidpid

www.kidpid.com

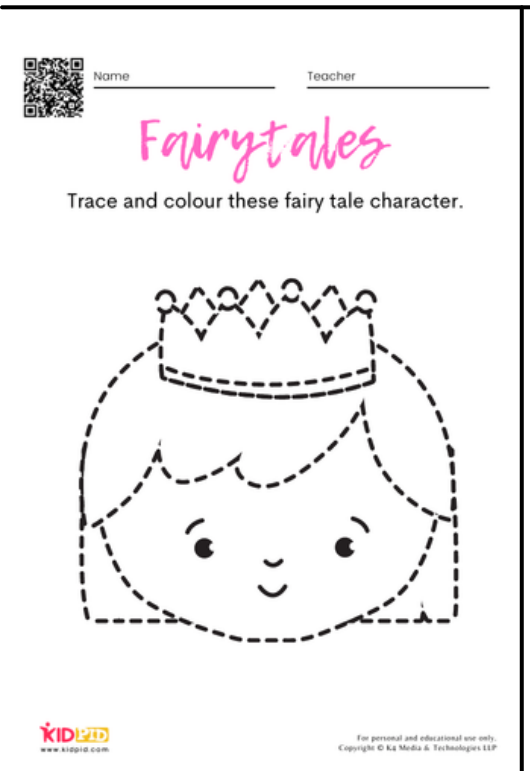

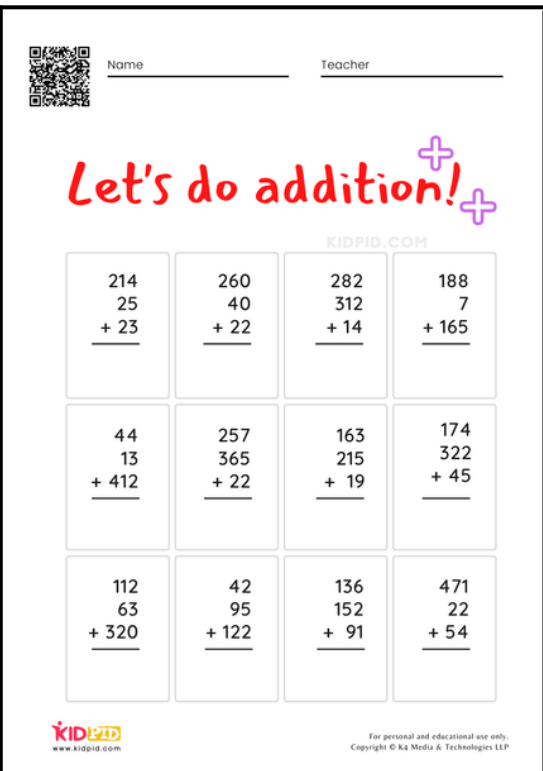

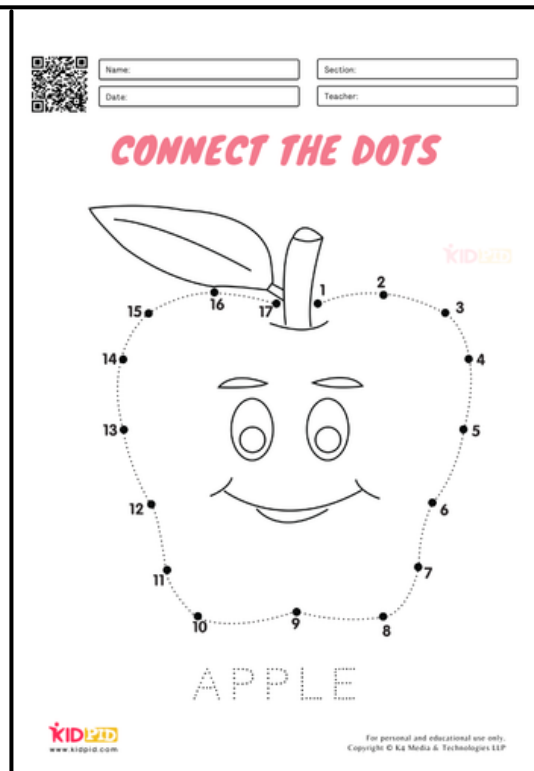